MULTIPLY and DIVIDE

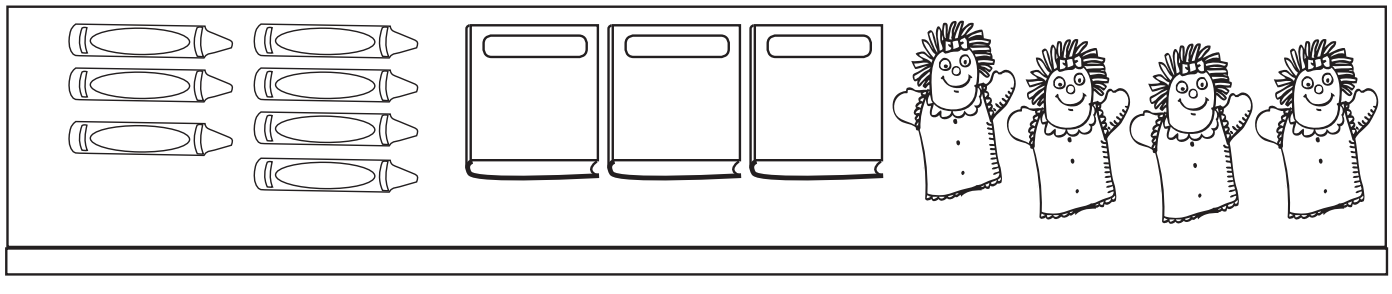

Mrs. Brown is packing Crayons Count boxes. Draw two big boxes on your paper.

The items in each box must be the same.

How many crayons can she put in each box? How many are left over? _____

How many books can she put in each box? How many are left over? _____

How many puppets can she put in each box? How many are left over? _____

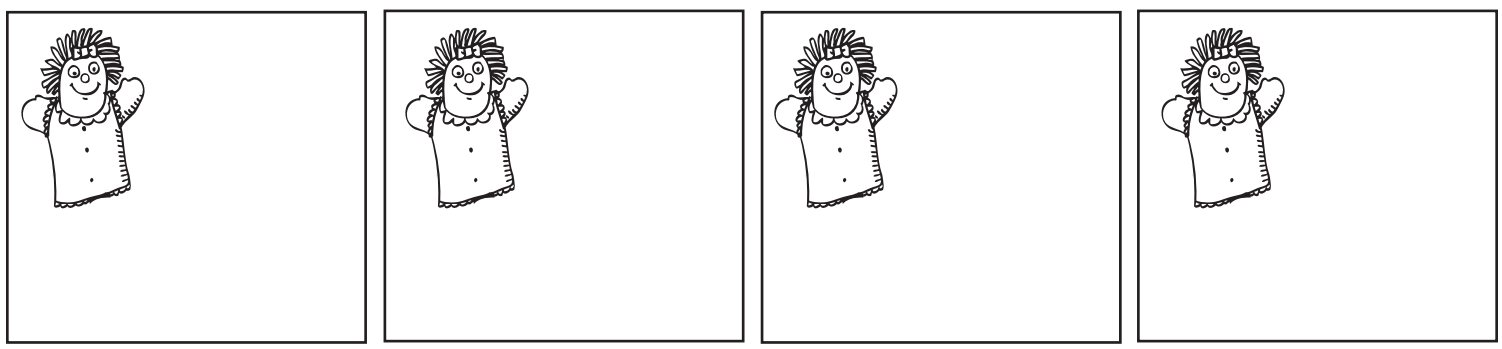

Mrs. Brown wants to put two building blocks in each box.
How many building blocks does she need?

Draw and colour them.

Crayons Count
A Project of Do Good Jamaica
www.doyouGOODjamaica.org/crayonscount
Facebook: Crayons Count | Twitter: @CrayonsCount
jackMandora