MULTIPLY and DIVIDE

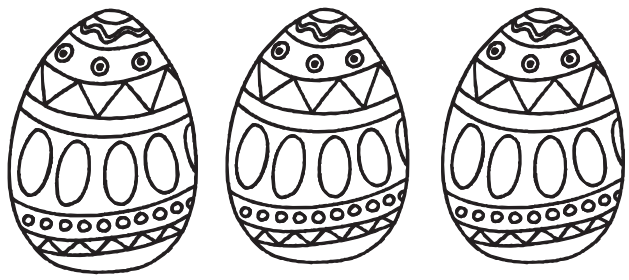

× 2

3 x 2= ◯

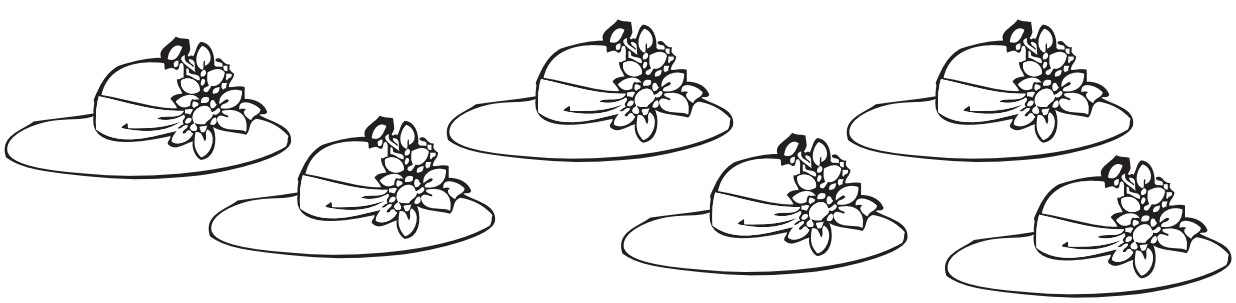

If we put the hats in two groups, how many hats are in each group? ◯

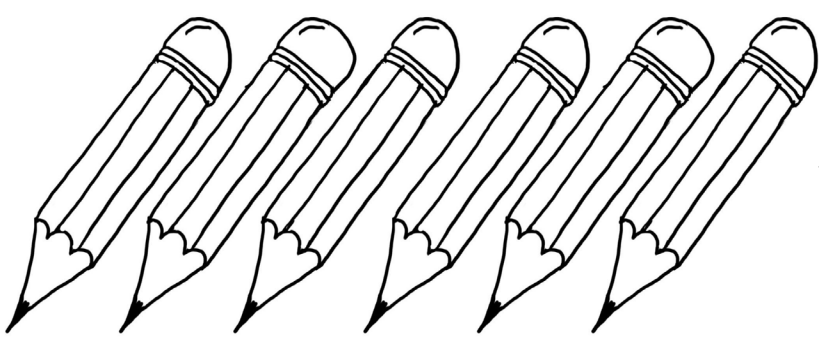

× 2

6 x 2= ◯